Pirate Subtraction

Write the answers in the circles.

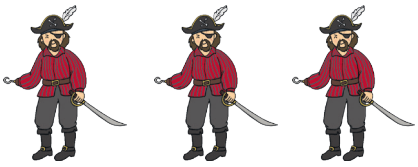

– 1 = ◯

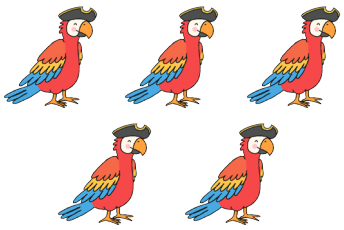

– 2 = ◯

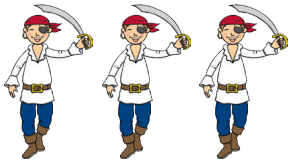

– 2 = ◯

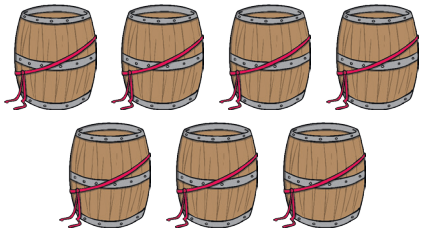

– 4 = ◯

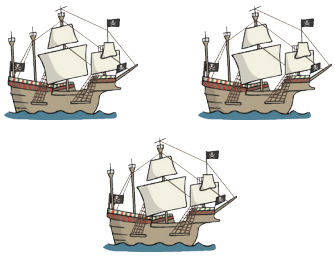

– 3 = ◯

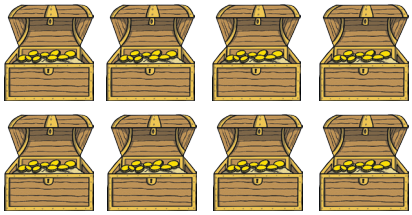

– 3 = ◯

Pirate Subtraction **Answers**

Write the answers in the circles.

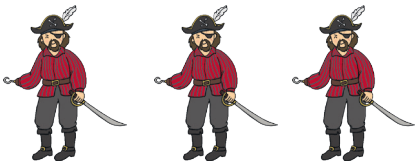

– 1 = 2

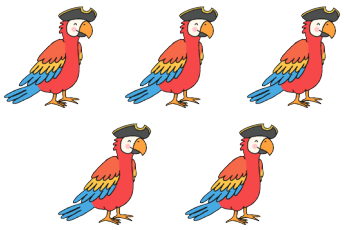

– 2 = 3

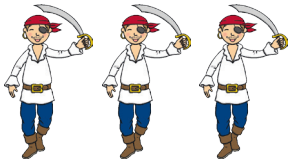

– 2 = 1

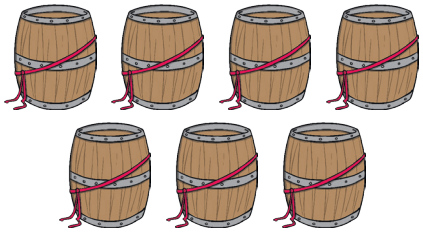

– 4 = 3

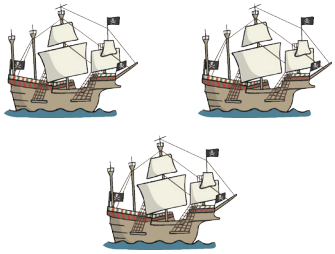

– 3 = 0

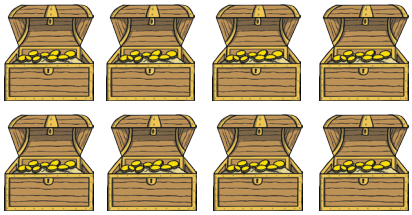

– 3 = 5